FLINN SCIENTIFIC

Name_____

DNA Staining Worksheet

1. Make sketches of your best DNA/cell observations:

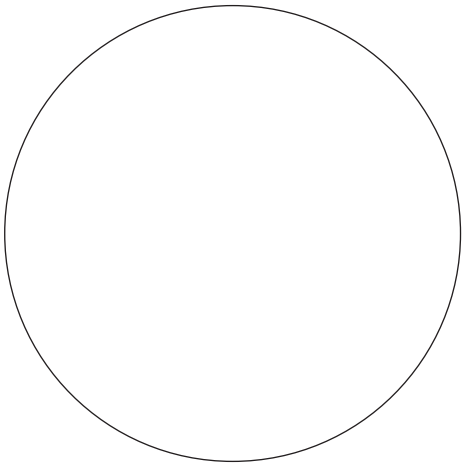

_____ X

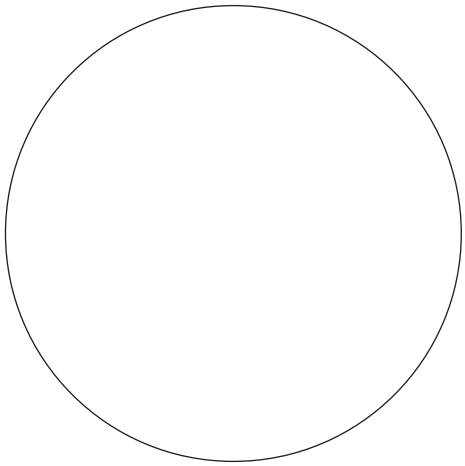

_____ X

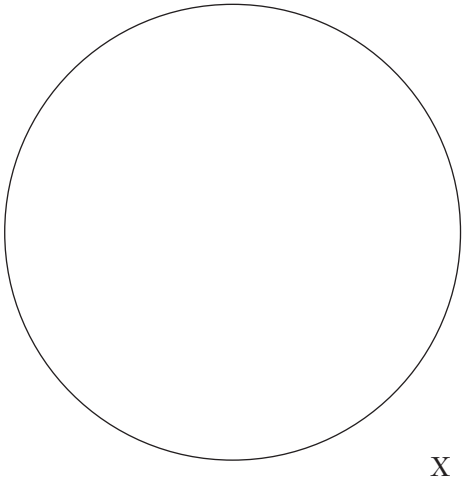

_____ X

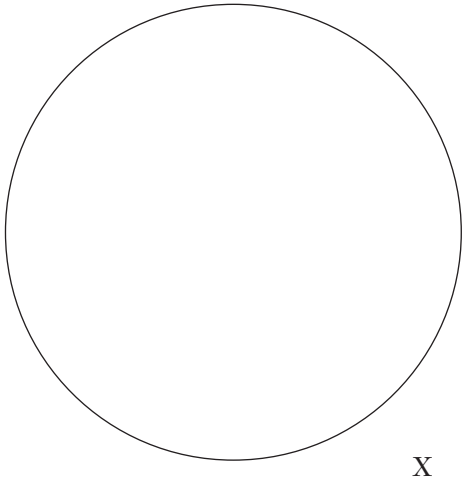

_____ X

2. Where in the cell is the DNA located?

3. How does the stained DNA compare in color to the other cellular parts?

4. When in a cell's life cycle does the DNA seem most visible?

5. Why is DNA considered to be such an important molecule of life?

© 2018, Flinn Scientific, Inc. All Rights Reserved. Reproduction permission is granted from Flinn Scientific, Inc. Batavia, Illinois, U.S.A. No part of this material may be reproduced or transmitted in any form or by any means, electronic or mechanical, including, but not limited to photocopy, recording, or any information storage and retrieval system, without permission in writing from Flinn Scientific, Inc.