FLINN SCIENTIFIC

Name_____

Human Senses Worksheet

Part I. Taste

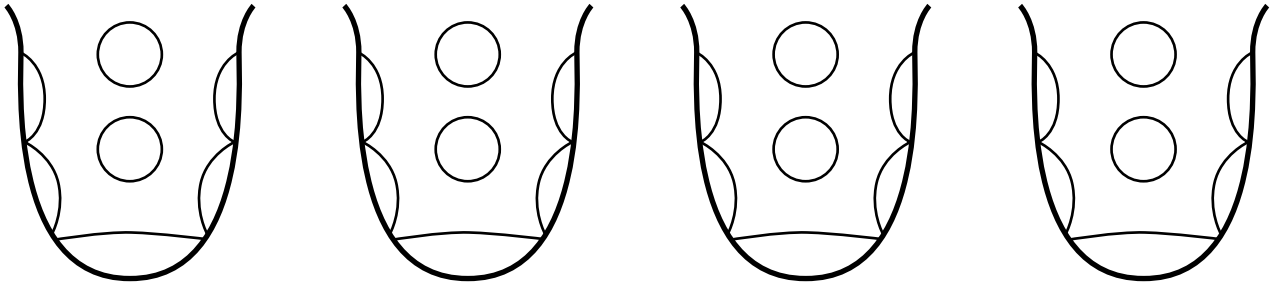

Sour **Sweet** **Bitter** **Salty**

Are specific taste receptors located in specific spots on your tongue? What does your data suggest?

Part II. Smell

Vial A: What was the smell of the solution in vial A? How did the smell get to your nose? How close to the vial were you when you first smelled it?

Vial B: Olfactory fatigue time _____. Recovery time _____.

Discuss any differences between your and your partner's fatigue and recovery time.

Part III. Smell and Taste

1. How do the senses of smell and taste affect our enjoyment of food?

© 2018, Flinn Scientific, Inc. All Rights Reserved. Reproduction permission is granted from Flinn Scientific, Inc. Batavia, Illinois, U.S.A. No part of this material may be reproduced or transmitted in any form or by any means, electronic or mechanical, including, but not limited to photocopy, recording, or any information storage and retrieval system, without permission in writing from Flinn Scientific, Inc.

Part IV. Touch/Two-Point Threshold

	Number of Points Felt				
Body Area	**1 Toothpick**	**5 mm**	**10 mm**	**15 mm**	**20 mm**
Fingertip					
Palm					
Back of Hand					
Forearm					
Calf					

1. Which area was able to distinguish between one and two points with the smallest distance? The most sensitive?

2. Which area was the least sensitive?

3. Why would it be beneficial to have areas that are more sensitive to touch than other areas?

Part V. Sight

1. What happens to the object?

2. What happens to the object?

3. Can you determine which of your eyes is dominant?

© 2018 Flinn Scientific, Inc. All Rights Reserved.

Visuals Worksheet

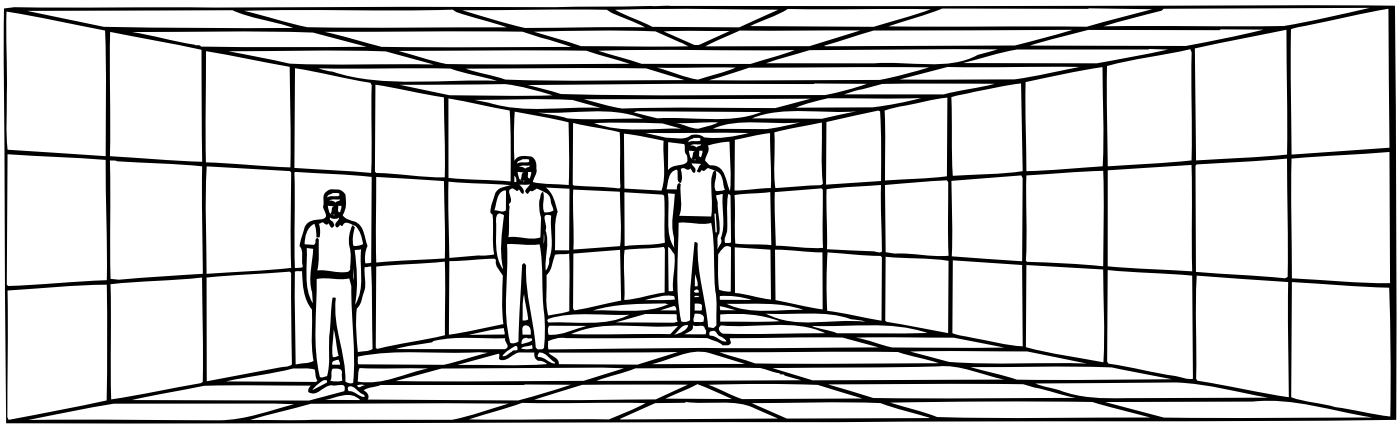

4. Which individual is the largest in the figure above?

5.

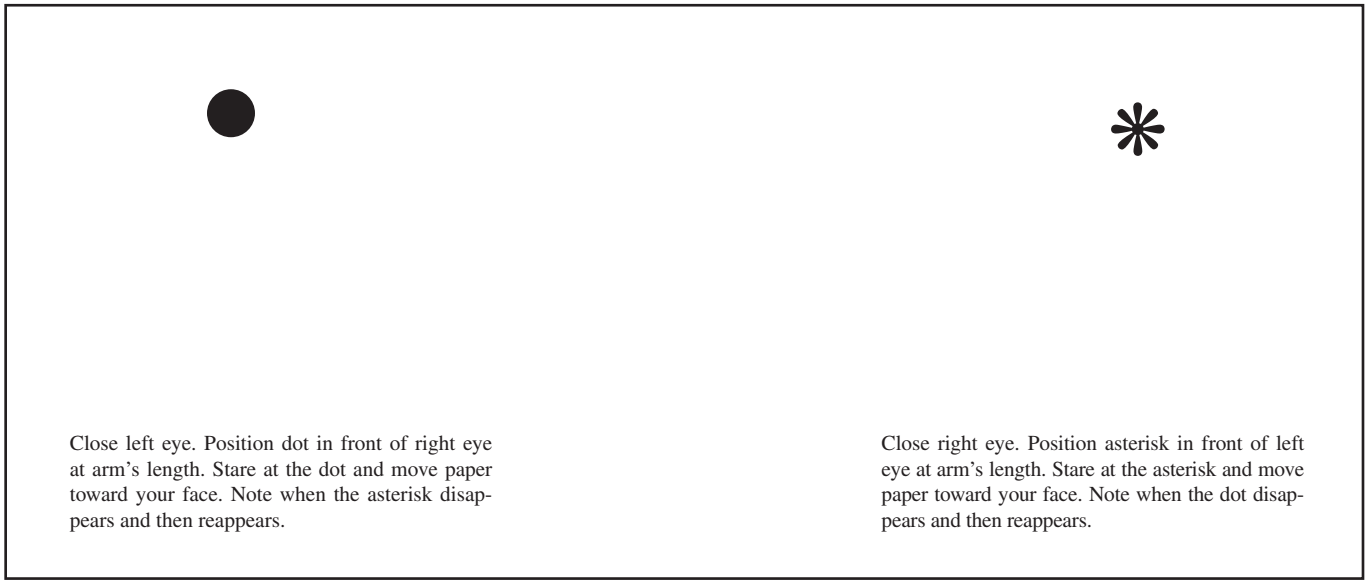

Use a ruler to measure each individual.

Blind Spot Visual Chart

© 2018 Flinn Scientific, Inc. All Rights Reserved.