Name: _____

Quantum Leap Target Sheet

Waist-Level

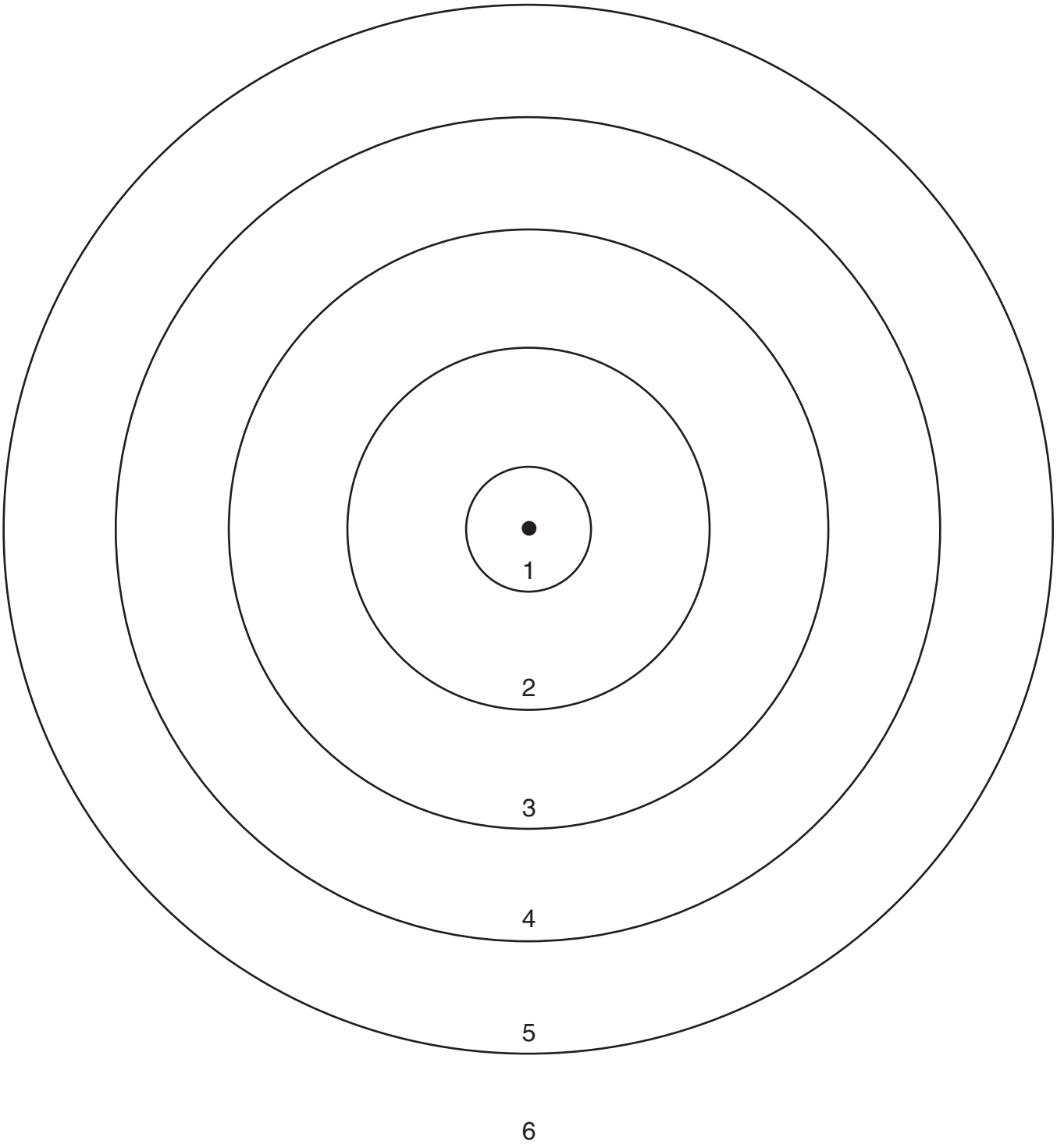

© 2019 Flinn Scientific, Inc. All Rights Reserved.

Name: _____

Quantum Leap Target Sheet

Eye-Level

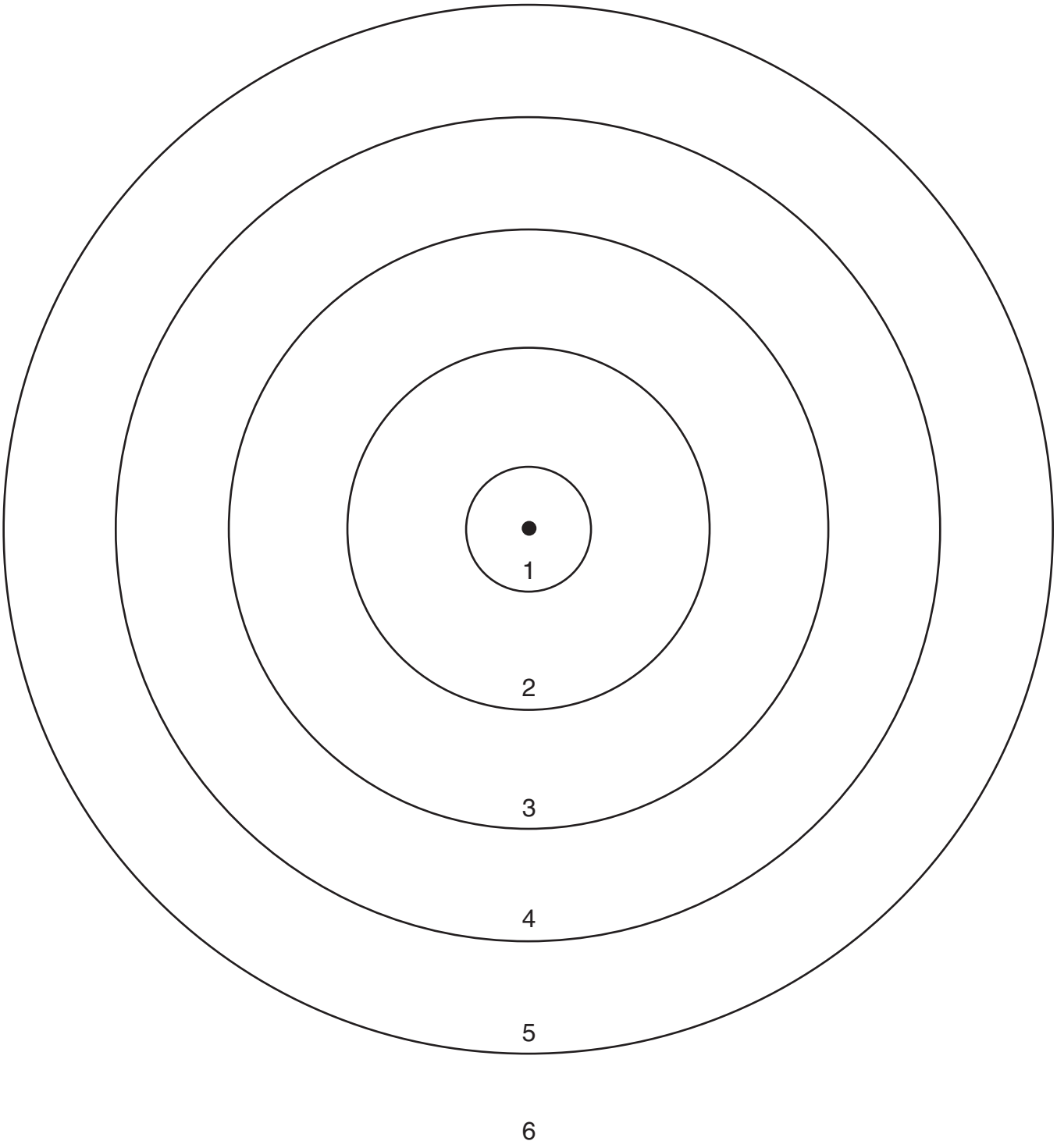

© 2019 Flinn Scientific, Inc. All Rights Reserved.

FLINN SCIENTIFIC

Name_____

Quantum Leap Data Sheet

Waist-Level

Tally Box

Area #	# of Hits
1	
2	
3	
4	
5	
6	

Eye-Level

Tally Box

Area #	# of Hits
1	
2	
3	
4	
5	
6	

© 2018, Flinn Scientific, Inc. All Rights Reserved. Reproduction permission is granted from Flinn Scientific, Inc. Batavia, Illinois, U.S.A. No part of this material may be reproduced or transmitted in any form or by any means, electronic or mechanical, including, but not limited to photocopy, recording, or any information storage and retrieval system, without permission in writing from Flinn Scientific, Inc.

Quantum Leap Graph Sheet

Waist-Level

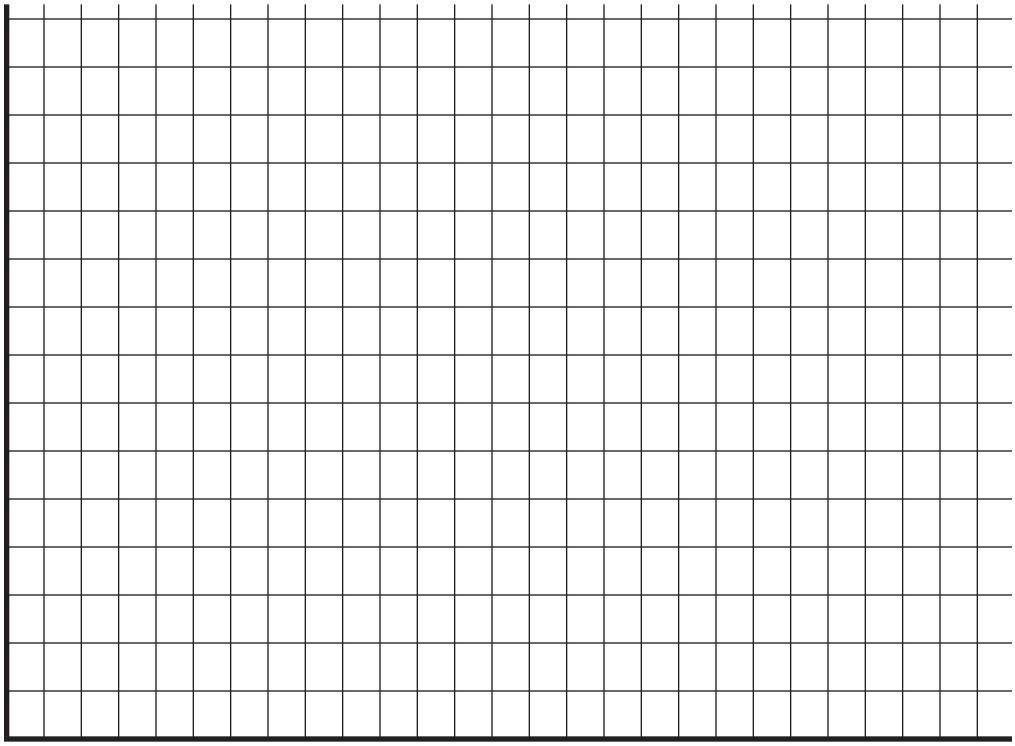

Eye-Level

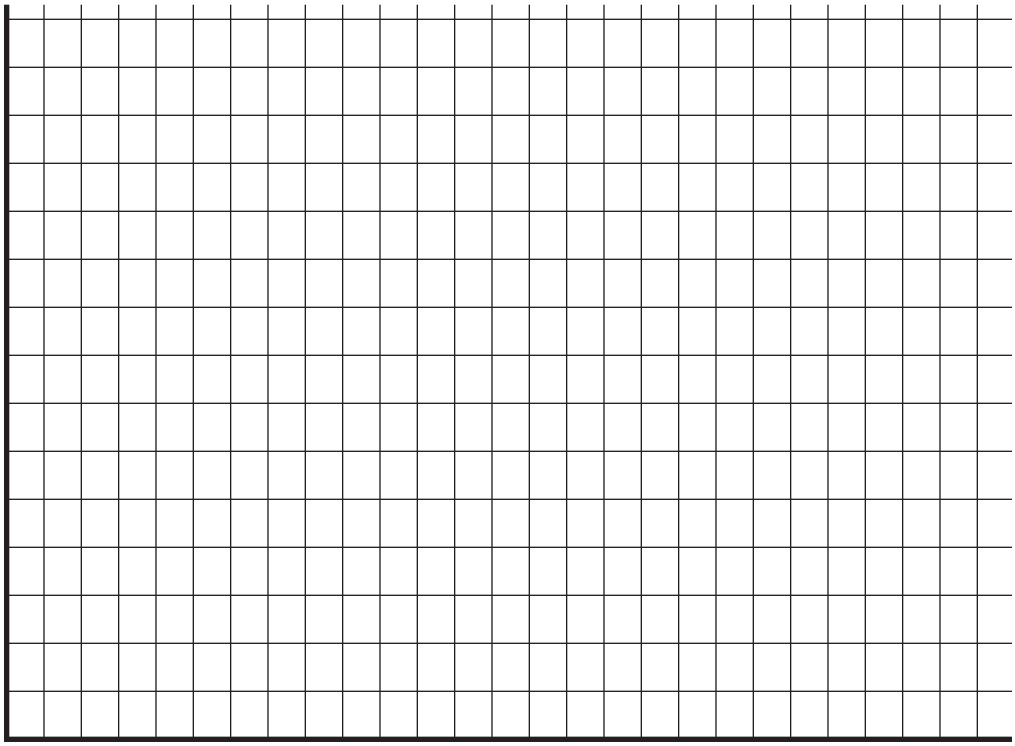

© 2016 Flinn Scientific, Inc. All Rights Reserved.

Quantum Leap Post-Lab Questions

Answer the following questions in the space provided below. Attach additional paper, if necessary.

1. Which area on *each* target sheet (Areas 1–6) received the most hits?

2. Why don't all the marbles dropped from a specified height land in the same spot?

3. As the distance from the nucleus (bull's-eye) increases, what happens to the probability of finding an electron (marble)?

4. What is the overall shape that the spots made on the target sheet? What differences can be seen between the waist-level target sheet and the eye-level target sheet?

5. Compare the heights of the bars on the waist-level graph and the eye-level graph. Explain the shift in the heights of the bars toward or away from the origin (Area 1).

6. Is there any way to predict the exact location of any *one* marble drop on the target? Explain.

7. Describe the relationship between the energy of an electron (drop height), and its probable distance (area number) away from the nucleus of an atom (bull's-eye).

© 2018 Flinn Scientific, Inc. All Rights Reserved.